Make equal parts

1

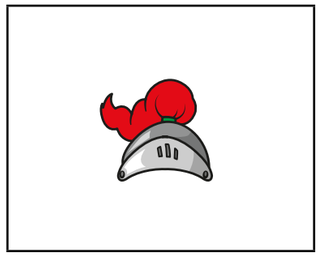

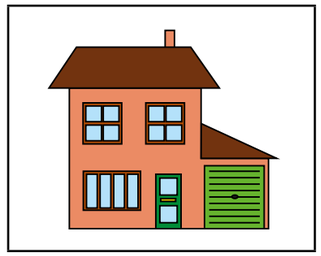

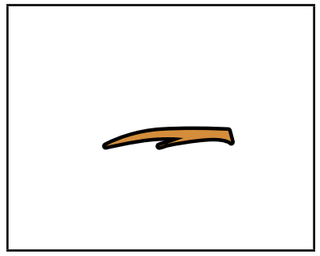

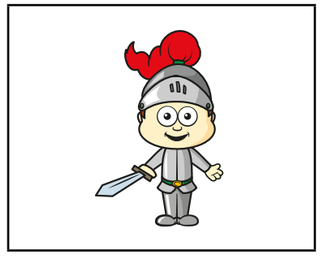

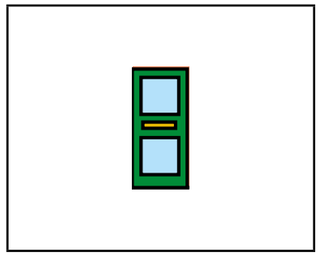

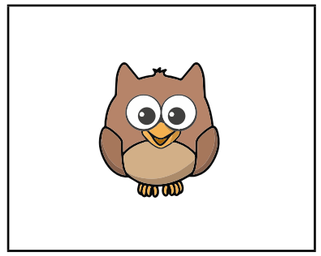

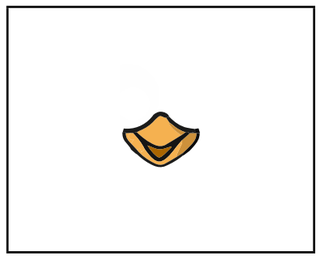

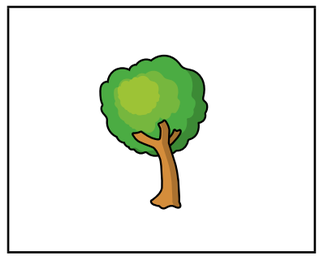

Match the part to the whole.

2 Complete the sentences.

a)

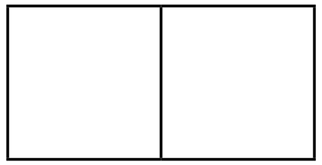

There are ☐ equal parts.

b)

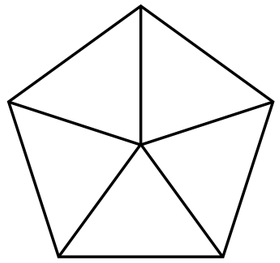

There are ☐ equal parts.

3 Complete the sentences.

a)

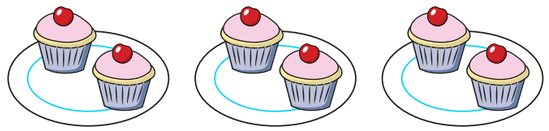

There are ☐ equal groups.

Each group has ☐ cakes.

© White Rose Maths 2019

b)

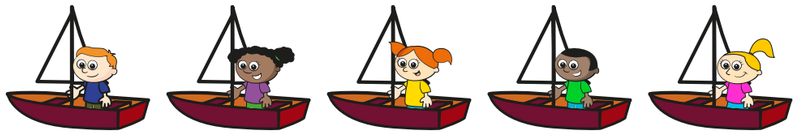

There are ☐ equal groups.

Each group has ☐ child.

4

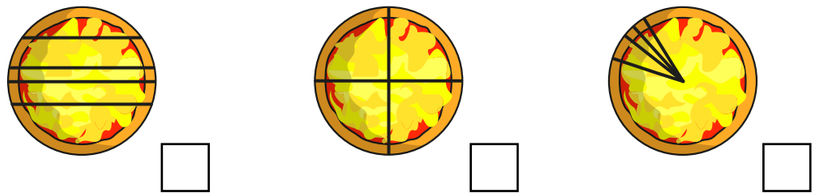

Tick the pizza that has been split into equal parts.

5

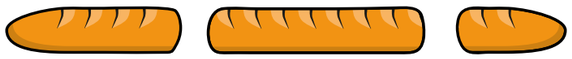

How do you know the loaf of bread is not in equal parts?

6

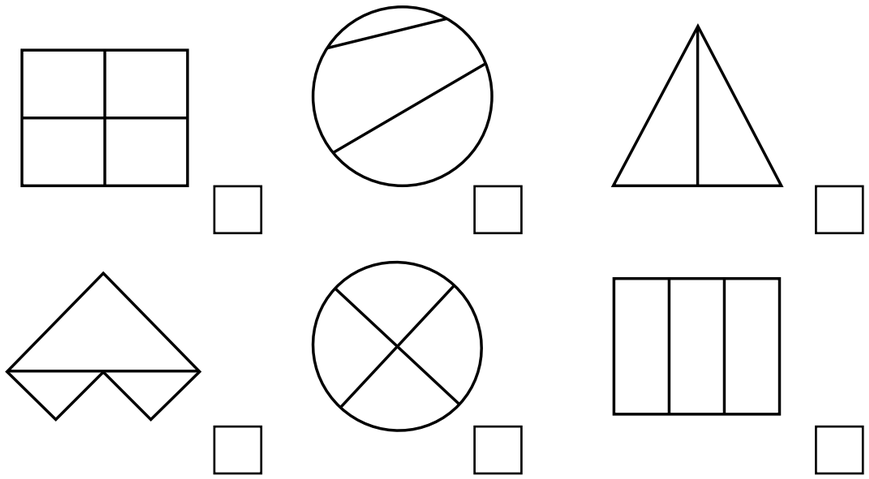

Tick the shapes that show equal parts.

7 Take 12 counters.

a) Show that you can make 2 equal groups.

b) Show that you cannot make 5 equal groups.

What other equal groups can you make?

8 Draw lines to split the shapes.

a)

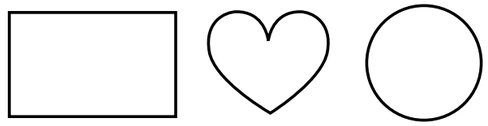

Split each shape into 2 equal parts.

b)

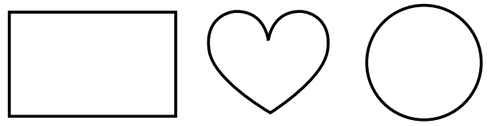

Split each shape into 2 parts that are not equal.

9 Here is one way to colour the square to show equal parts.

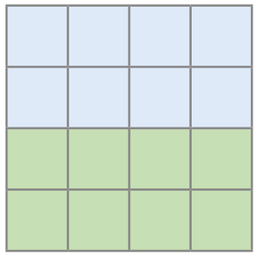

Find two more ways to colour the square to show equal parts.

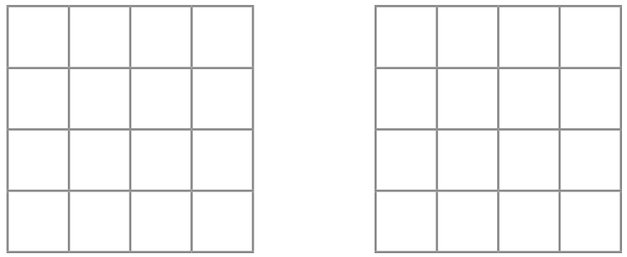

© White Rose Maths 2019